Downloaded From: http://upscportal.com

Union Public Service Commission

CSAT Paper-2 "Test Booklet Series - B"

Directions for the following 2 (two) items

Read the following passage and answer the two items that follow. Your answers to these items should be based on the passage only.

Passage

Ecological research over the last quarter of the century has established the leterious effects of habitat fragmentation due to mining highways and such other intrusions on forests. When a large block of forests gets fragmented into smaller bits, the edges of all these bits come into contact with human activities resulting in the degradation of the entire forests. Continuity of forested landscapes and corridors gets disrupted affecting several extinction-prone species of wildlife. Habitat fragmentation is therefore considered as the most serious threat to biodiversity conservation. Ad hoc grants of forest lands to mining companies coupled with rampant illegal mining is aggravating this threat.

1. What is the central focus of this passage ?

   (a) Illegal mining in forests

   (b) Extinction of wildlife

   (c) Conservation of nature

   (d) Disruption of habitat

2. What is the purpose of maintaining the continuity of forested landscapes and corridors ?

   1. Preservation of biodiversity
   2. Management of mineral resources
   3. Grant of forest lands for human activities

   Select the Correct answer using the codes given below:

   (a) 1 only

   (b) 1 and 2

   (c) 2 and 3

   (d) 1, 2 and 3

3. In a rare coin collection, there is one gold coin for every three non-gold coins. 10 more gold coins are added to the collection and the ratio of gold coins to non-gold coins would be 1 : 2. Based on the information, the total number of coins in the collection now becomes

   (a) 90

   (b) 80

   (c) 60

   (d) 50

4. A gardener has 1000 plants. He wants to plant them in such a way that the number of rows and the number of columns remains the same. What is the minimum number of plants that he needs more for this purpose?

   (a) 14

   (b) 24

   (c) 32

   (d) 34

5. A Sum of ₹ 700 has to be used to give seven cash prizes to the students of a school for their overall academic performance. If each prize is ₹ 20 less than its preceding prize, what is the least value of the prize ?

   (a) ₹ 30

   (b) ₹ 40

   (c) ₹ 60

   (d) ₹ 80

Downloaded From: http://upscportal.com

Downloaded From: http://upscportal.com

6. Out of 120 applications for a post, 70 are male and 80 have a driver's license. What is the ratio between the minimum to maximum number of males having driver's license ?

(a) 1 to 2

(b) 2 to 3

(c) 3 to 7

(d) 5 to 7

7. In a garrison, there was food for 1000 soldiers for one month. After 10 days, 1000 more soldiers joined the garrison. How long would the soldiers be able to carry on with the remaining food ?

(a) 25 days

(b) 20 days

(c) 15 days

(d) 10 days

8. The tank-full petrol in Arun's motor-cycle lasts for 10 days. If he starts using 25% more everyday, how many days will the tank-full petrol last ?

(a) 5

(b) 6

(c) 7

(d) 8

9. A person can walk a certain distance and drive back in six hours. He can also walk both ways in 10 hours. How much time will he take to drive both ways ?

(a) Two hours

(b) Two and a half hours

(c) Five and a half hours

(d) Four hours

Directions for the following 8 (eight) items :

Read the following four passage and answer the items that follow each passage. Your answers to these items should be based on the passage only.

Passage – 1

The subject of democracy has become severely muddled because of the way the rhetoric surrounding it has been used in recent years. There is, increasingly, an oddly confused dichotomy between those who want to 'impose' democracy on countries in the non-Western world (in these countries' 'own interest', for course) and those who are opposed to such 'imposition' (because of the respect for the countries' 'own ways'). But the entire language of 'imposition', used by both sides, is extraordinary inappropriate since it makes the implicit assumption that democracy belongs exclusively to the West, taking it to be a quintessentially 'Western' idea which has originated and flourished only in the West.

But the thesis and the pessimism it generates about the possibility of democratic practice in the world would be extremely hard to justify. There were several experiments in local democracy in ancient India. Indeed, in understanding the roots of democracy in the world, we have to take an interest in the history of people participation and public reasoning in different parts of the world. We have to look beyond thinking of democracy only in terms of European and American evolution. We would fail to understand the pervasive demands for participatory living, on which Aristotle

Downloaded From: http://upscportal.com

Downloaded From: http://upscportal.com

spoke with far-reaching insight, if we take democracy to be a kind of a specialized cultural product of the West.

It cannot, of course, be doubted that the institutional structure of the contemporary practice of democracy is largely the product of European and American experience over the last few centuries. This is extremely important to recognize since these developments in institutional formats were immensely innovative and ultimately effective. There can be little doubt that there is a major 'Western' achievement here.

10. Which of the following is closest to the view of democracy as mentioned in the above passage ?

(a) The subject of democracy is a muddle due to a desire to portray it as a Western concept, 'alien' to non-Western countries.

(b) The language of imposition of democracy is inappropriate. There is, however, a need to consider this concept in the backdrop of culture of 'own ways' of non-Western society.

(c) While democracy is not essentially a Western idea belonging exclusively to the West, the institutional structure of current democratic practices has been their contribution.

(d) None of the Statements (a), (b) and (c) given above is correct

11. With reference to the passage, the following assumptions have been made :

1. Many of the non-Western countries are unable to have democracy because they take democracy to be a specialized cultural product of the West.

2. Western countries are always trying to impose democracy on non-Western countries.

Which of the above is/are valid assumption/assumptions ?

(a) 1 only

(b) 2 only

(c) Both 1 and 2

(d) Neither 1 nor 2

UPSC PORTAL

Passage – 2

Corporate governance is based on principles such as conducting the business with all integrity and fairness, being transparent with regard to all transactions, making all the necessary disclosures and decisions, complying with all the laws of the land, accountability and responsibility towards the stakeholders and commitment to conducting business in an ethical manner. Another point which is highlighted on corporate governance is the need for those in control to be able to distinguish between what are personal and corporate funds while managing a company.

Fundamentally, there is a level of confidence thatis associated with a company that is known to have good corporate governance. The presence of an

Downloaded From: http://upscportal.com

Downloaded From: http://upscportal.com

active group of independent directors on the board contributes a great deal towards ensuring confidence in the market. Corporate governance is known to be one of the criteria that foreign institutional investors are increasingly depending on when deciding on which companies to invest in. It is also known to have a positive influence on the share price of the company. Having a clean image on the corporate governance front could also make it easier for companies to source capital at more reasonable costs. Unfortunately, corporate governance often becomes the centre of discussion only after the exposure of a large scam.

12. According to the passage, which of the following should be the practice/practices in good corporate governance ?
    1. Companies should always comply with labour and tax laws of the land.
    2. Every company in the country should have a government representative as one of the independent directors on the board to ensure transparency.
    3. The manager of a company should never invest his personal funds in the company.

    Select the correct answer using the codes given below:

    (a) 1 only

    (b) 2 and 3 only

    (c) 1 and 3 only

    (d) 1, 2 and 3

13. According to the passage, which of the following is/are the major benefit/benefits of good corporate governance ?
    1. Good corporate governance leads to increase in share price of the company.
    2. A company with good corporate governance always increases its business turnover rapidly.
    3. Good corporate governance is the main criterion for foreign institutional investors when they decide to buy a company.

    Select the correct answer using the codes given below :

    (a) 1 only

    (b) 2 and 3 only

    (c) 1 and 3 only

    (d) 1, 2 and 3

UPSC PORTAL

Passage – 3

Malnutrition most commonly occurs between the ages of six months and two years. This happens despite the child's food requirements being less than that of an older child. Malnutrition is often attributed to poverty, but it has been found that even in households where adults eat adequate quantities of food, more than 50 per cent of children-under-five do not consume enough food. The child's dependence on someone else to feed him/her is primarily responsible for the malnutrition. Very often the mother is working and the responsibility of feeding the young child is left to an older sibling. It is therefore crucial to increase awareness regarding the child's food needs and how to satisfy them.

Downloaded From: http://upscportal.com

Downloaded From: http://upscportal.com

14. According to the passage, malnutrition in children can be reduced
    (a) if the children have regular intake of food.
    (b) after they cross the age of five.
    (c) if the food needs of younger children are known
    (d) if the responsibility of feeding younger children is given to adults.

15. According to the author, poverty is not the main cause of malnutrition, but the fact that
    1. taking care of younger ones is not a priority for working mothers.
    2. awareness of nutritional needs is not propagated by the Public Health authorities.

    Select the correct answer using the codes given below
    (a) 1 only
    (b) 2 only
    (c) Both 1 and 2
    (d) Neither 1 nor 2

Passage – 4

A number of empirical studies find that farmers are risk-averse, though only moderately in many cases. There is also evidence to show that farmers' risk aversion results in cropping patterns and input use designed to reduce risk rather than to maximize income. Farmers adopt a number of strategies to manage and cope with agricultural risks. These include practices like crop and field diversification, non-farm employment storage of stocks and strategic migration of family members. There are also institutions ranging from share tenancy to kinship, extended family and informal credit agencies. One major obstacle to risk sharing by farmers is that the same type of risks can affect a large number of farmers in the region. Empirical studies show that the traditional methods are not adequate. Hence there is a need for policy interventions, especially measures that cut across geographical regions.

Policies may aim to tackling agricultural risks directly or indirectly. Examples of risk-specific policies are crop insurance, price stabilization and the development of varieties resistant to pests and diseases. Policies which affect risk indirectly are irrigation, subsidized credit and access to information. No single risk-specific policy is sufficient to reduce risk and is without side-effects, whereas policies not specific to risk influence the general situation and affect risks only indirectly. Crop insurance, as a policy measure to tackle agricultural risk directly, deserves careful consideration in the Indian context and in many other developing countries – because the majority of farmers depend on rain-fed agriculture and in many areas yield variability is the predominant cause of their income instability.

Downloaded From: http://upscportal.com

Downloaded From: http://upscportal.com

16. The need for policy intervention to mitigate risks in agriculture is because

(a) Farmers are extremely risk-averse.

(b) Farmers do not know how to mitigate risks.

(c) The methods adopted by farmers and existing risk sharing institutions are not adequate.

(d) Majority of farms depend on rain-fed agriculture.

17. Which of the following observations emerges from the above passage?

(a) One can identify a single policy that can reduce risk without any side-effect.

(b) No single risk-specific policy is sufficient to reduce agricultural risk.

(c) Policies which affect risk indirectly can eliminate it.

(d) Government's policy intervention can mitigate agricultural risk completely.

18. Consider the following statements :

(i) A primary group is relatively smaller in size.

(ii) Intimacy is an essential characteristic of a primary group.

(iii) A family may be an example of a primary group.

In the light of the above statements, which one of the following is true?

(a) All families are primary groups.

(b) All primary groups are families

(c) A group of smaller size is always a primary group

(d) Members of a primary group know each other intimately.

19. Four friends A, B, C and D distribute some money among themselves in such a manner that A gets one less than B, C gets 5 more than D, D gets 3 more than B. Who gets the smallest amount ?

(a) A

(b) B

(c) C

(d) D

Directions for the following 4 (four) items :

Read the following statements and answer the four items that follow :

Five cities P, Q, R, S and T are connected by different modes of transport as follows :

P and Q are connected by boat as well as rail

S and R are connected by bus and boat.

Q and T are connected by air only

P and R are connected by boat only

T and R are connected by rail and bus.

20. Which mode of transport would help one to reach R starting from Q but without changing the mode of transport ?

(a) Boat

(b) Rail

(c) Bus

(d) Air

21. If a person visits each of the places starting from P and gets back to P, which of the following places must he visit twice?

(a) Q

(b) R

(c) S

(d) T

Downloaded From: http://upscportal.com

Downloaded From: http://upscportal.com

22. Which one of the following pairs of cities is concerned by any of the routes directly without going to any other city?
(a) P and T
(b) T and S
(c) Q and R
(d) None of these

23. Between which two cities among the pairs of cities given below are there maximum travel options available?

(a) Q and S
(b) P and R
(c) P and T
(d) Q and R

Directions for the following 3 (three) items:
Read the following passage and answer the three items that follow:

A tennis coach is trying to put together a team of four players for the forthcoming tournament. For this 7 players are available: makes A, B and C; and females W, X, Y and Z. All players have equal capability and at least 2 males will be there in the team. For a team of four, all players must be able to play with each other. But, B cannot play with W, C cannot play with Z and W cannot play with Y.

24. If Y is selected and B is rejected, the team will consist of which one of the following groups?
(a) A, C, W and Y
(b) A, C, X and Y
(c) A, C, Y and Z
(d) A, W, Y and Z

25. If B is selected and Y is rejected, the team will consist of which one of the following groups?

(a) A, B, C and W
(b) A, B, C and Z
(c) A, B, C and X
(d) A, W, Y and Z

26. If all the three males are selected, then how many combinations of four member teams are possible?

(a) 1

(b) 2

(c) 3

(d) 4

27. The music director of a film wants to select four persons to work on different aspects of the composition of a piece of music. Seven persons are available for this work; they are Rohit, Tanya, Shobha, Kaushal, Kunal, Mukesh and Jaswant.

Rohit and Tanya will not work together. Kunal and Shobha will not work together. Mukesh and Kunal want to work together.

Which of the following is the most acceptable group of people that can be selected by the music director?

(a) Rohit, Shobha, Kunal and Kaushal

(b) Tanya, Kaushal, Shobha and Rohit

(c) Tanya, Mukesh, Kunal and Jaswant

(d) Shobha, Tanya, Rohit and Mukesh

Downloaded From: http://upscportal.com

Downloaded From: http://upscportal.com

28. Five people A, B, C, D and E are seated about a round table. Every chair is spaced equidistant from adjacent chairs. (i) C is seated next to A.
(ii) A is seated two seats from D.
(iii) B is not seated next to A.
Which of the following must be true?
(I) D is seated next to B.
(II) E is seated next to A.
Select the correct answer from the codes given below:
(a) I only
(b) II only
(c) Both I and II
(d) Neither I and II

Directions for the following 3 (three) items:

Examine carefully the following statements and answer three items that follow:

Out of four friends A, B, C and D,

A and B play football and cricket,

B and C play cricket and hockey,

A and D play basketball and football,

C and D play hockey and basketball.

29. Who does not play hockey?
(a) D
(b) C
(c) B
(d) A

30. Who plays football, basketball and hockey?
(a) D
(b) C
(c) B
(d) A

31. Which game do B, C and D play?
(a) Basketball
(b) Hockey
(c) Cricket
(d) Football

32. 'Geeta is older than her cousin Meena. Meena's brother Bipin is older than Geeta. When Meena and Bipin visit Geeta, they like to play chess. Meena wins the game more often than Geeta.
Based on the above information, four conclusions, as given below, have been made. Which one of these logically follows from the information given above?
(a) While playing chess with Geeta and Meena, Bipin often loses.
(b) Geeta is the oldest among the three.
(c) Geeta hates to lose the game.
(d) Meena is the youngest of the three.

Directions for the following 4 (four) items:

Read the following passage and answer the four items that follow. Your answers to these items should be based on the passage only.

Passage

Financial markets in India have acquired greater depth and liquidity over the years. Steady reforms since 1991 have led to growing linkage ad integration of the Indian economy and its financial system with the global economy. Weak global economic prospects and continuing uncertainties in the international

Downloaded From: http://upscportal.com

Downloaded From: http://upscportal.com

financial markets therefore, have had their impact on the emerging market economies. Sovereign risk concerns, particularly in the Euro area, affected financial markets for the greater part of the year, with the contagion of Greece's sovereign debt problem spreading to Indiaand other economies by way of higher-than-normal levels of volatility.

The funding constraints in international financial markets could impact both the availability and cost of foreign funding for banks and corporates. Since the India financial system is bank dominated, bank's ability to withstand stress is critical to overall financial stability. Indian banks, however, remain robust, notwithstanding a decline in capital to risk-weighted assets ratio and a rise in non-performing asset levels in the recent past. Capital adequacy levels remain above the regulatory requirements. The financial market infrastructure continues to function without any major disruption. With further globalization, consolidation, deregulation, and diversification of the financial system, the banking business may become more complex and riskier. Issues like risk and liquidity management and enhancing skill therefore assume greater significance.

33. According to the passage, the financial markets in the emerging market economies including India had the adverse impact in recent years due to

1. weak global economic prospects.
2. uncertainties in the international financial markets.
3. sovereign risk concerns in the Euro area.
4. bad monsoons and the resultant crop loss.

Select the correct answer using the codes given below:

(a) 1 and 2 only
(b) 1, 2 and 3
(c) 2 and 3 only
(d) 2, 3 and 4

34. The Indian financial markets are affected by global changes mainly due to the

(a) increased inflow of remittances from abroad.
(b) enormous increase in the foreign exchange reserves.
(c) Growing global linkages and integration of the Indian financial markets.
(d) Contagion of Greece's sovereign debt problem.

35. According to the passage, in the Indian financial system, banks' ability to withstand stress is critical to ensure overall financial stability because Indian financial system is

(a) controlled by the Government of India.
(b) less integrated with banks.
(c) controlled by Reserve Bank of India.
(d) dominated by banks.

Downloaded From: http://upscportal.com

Downloaded From: http://upscportal.com

36. Risk and liquidity management assumes more importance in the Indian banking system in future due to

1. further globalization.
2. more consolidation and deregulation of the financial system.
3. further diversification of the financial system.
4. more financial inclusion in the economy

Select the correct answer using the code given below:

(a) 1, 2 and 3
(b) 2, 3 and 4
(c) 1 and 2 only
(d) 3 and 4 only

37. There are five hobby clubs in a college viz., photography, yachting, chess, electronics and gardening. The gardening group meets every second day, the electronics group meets every third day, the chess group meets every fourth day, the yachting group meets every fifth day and the photography group meets every sixth day. How many times to all the five groups meet on the same day within 180 days?

(a) 3
(b) 5
(c) 10
(d) 18

38. A, B, C, D and E belong to five different cities P, Q, R, S and T (not, necessary in that order). Each one of them comes from a different city. Further it is given that:

1. B and C do not belong to Q.
2. B and E do not belong to P and R.
3. A and C do not belong to R, S and T.
4. D and E do not belong to Q and T.

Which one of the following statements is not correct?

(a) C belongs to P
(b) D belongs to R
(c) A belongs to Q
(d) B belongs to S

39. Seven men, A, B, C, D, E, F and G are standing in a queue in that order. Each one is wearing a cap of a different colour like violet, indigo, blue, green, yellow, orange and red. D is able to see in front of him green and blue, but not violet. E can see violet and yellow, but not red. G can see caps of all colours other than orange. If E is wearing an indigo coloured cap, then the colour of the cap worn by F is

(a) Blue
(b) Violet
(c) Red
(d) Orange

40. There are some balls of red, green and yellow colour lying on a table. There are as many red balls as there are yellow balls. There are twice as many yellow balls as there are green ones. The number of red balls

(a) is equal to the sum of yellow and green balls.
(b) is double the number of green balls.
(c) is equal to yellow balls minus green balls.
(d) cannot be ascertained.

Downloaded From: http://upscportal.com

Downloaded From: http://upscportal.com

Directions for the following 2 (two) items:

Read the following passage and answer the two items that follow. Your answers to these items should be based on the passage only.

Passage

Crude mineral oil comes out of the earth as a thick brown or black liquid with a strong smell. It is a complex mixture of many different substances, each with its own individual qualities. Most of them are combinations of hydrogen and carbon in varying proportions. Such hydrocarbons are also found in other forms such as bitumen, asphalt and natural gas. Mineral oil originates from the carcasses of tiny animals and from plants that live in the sea. Over millions of years, these dead creatures form large deposits under the sea-bed; and ocean currents cover them with a blanket of sand and silt. As this mineral hardens, it becomes sedimentary rock and effectively shuts out the oxygen, so preventing the complete decomposition of the marine deposits underneath. The layers of sedimentary rock become thicker and heavier. Their pressure produces into crude oil in a process that is still going on today.

41. Mineral oil deposits under the sea do not get completely decomposed because they

(a) are constantly washed by the ocean currents.

(b) become rock and prevent oxygen from entering them.

(c) Contain a mixture of hydrogen and carbon.

(d) are carcasses of organisms lying in saline conditions.

42. Sedimentary rock leads to the formation of oil deposits because

(a) there are no saline conditions below it.

(b) it allows some dissolved oxygen to enter the dead organic matter below it.

(c) Weight of overlying sediment layers causes the production of heat.

(d) it contains the substances that catalyze the chemical reactions required to change dead organisms into oil.

43. In a class of 45 students, a boy is ranked 20th. When two boys joined, his rank was dropped by one. What is his new rank from the end ?

(a) 25th

(b) 26th

(c) 27th

(d) 28th

44. A thief running at 8 km/hr is chased by a policeman whose speed is 10 km/hr. If the thief is 100 m ahead of the policeman, then the time required for the policeman to catch the thief will be

(a) 2 min

(b) 3 min

(c) 4 min

(d) 6 min

45. A train travels at a certain average speed for a distance of 63 km and then travels a distance of 72 km at an average speed of 6 km/hr more than its original speed. If it takes 3 hours to complete the total journey, what is the original speed of the train in km/hr ?

(a) 24

(b) 33

(c) 42

(d) 66

Downloaded From: http://upscportal.com

Downloaded From: http://upscportal.com

Directions for the following 7 (seven) items:

Read the following two passages and answer the items that follow each passage. Your answers to these items should be based on the passages only.

Passage - 1

The law in many parts of the world increasingly restricts the discharge of agricultural slurry into watercourses. The simplest and often the most economically sound practice returns the material to the land as semisolid manure or as sprayed slurry. This dilutes its concentration in the environment to what might have occurred in a more primitive and sustainable type of agriculture and converts pollutant into fertilizer. Soil microorganisms decompose the organic components of sewage and slurry and most of the mineral nutrients become available to be absorbed again by the vegetation.

The excess input of nutrients, both nitrogen and phosphorus – based, from agricultural runoff (and human sewage) has caused many 'healthy' *oligotrophic* lakes (low nutrient concentrations, low plant productivity with abundant water weeds, and clear water) to change to *eutrophic* condition where high nutrient inputs lead to high phytoplankton productivity (sometimes dominated by bloom-forming toxic species). This makes the water turbid, eliminates large plants and, in the worst situations, leads to anoxia and fish kills; so called *cultural* eutrophication. Thus, important ecosystem services are lost, including the provisioning service of wild-caught fish and the cultural services associated with recreation.

The process of cultural eutrophication of lakes has been understood for some time. But only recently did scientists notice huge 'dead zones' in the oceans near river outlets, particularly those draining large catchment areas such as the Mississippi in North America and the Yangtze in China. The nutrient-enriched water flows through steams, rivers and lakes, and eventually to the estuary and ocean where the ecological impact may be huge, killing virtually all invertebrates and fish in areas up to 70,000 km^2 in extent. More than 150 sea areas worldwide are now regularly starved of oxygen as a result of decomposition of algal blooms, fuelled particularly by nitrogen from agricultural runoff of fertilizers and sewage from large cities. Oceanic dead zones are typically associated with industrialized nations and usually lie off countries that subsidize their agriculture, encouraging farmers to increase productivity and use more fertilizer.

Downloaded From: http://upscportal.com

Downloaded From: http://upscportal.com

46. According to the passage, why should the discharge of agricultural slurry into watercourses be restricted ?

1. Losing nutrients in this way is not a good practice economically.

2. Watercourses do not contain the microorganisms that can decompose organic components of agricultural slurry.

3. The discharge may lead to the eutrophication of water bodies.

Select the correct answer using the code given below.

(a) 1 only

(b) 2 and 3 only

(c) 1 and 3 only

(d) 1, 2 and 3

47. The passage refers to the conversion of "pollutant to fertilizer". What is pollutant and what is fertilizer in this context ?

(a) Decomposed organic component of slurry is pollutant and microorganisms in soil constitute fertilizer.

(b) Discharged agricultural slurry is pollutant and decomposed slurry in soil is fertilizer.

(c) Sprayed slurry is pollutant and watercourse is fertilizer.

(d) None of the above expressions is correct in this context.

48. According to the passage, what are the effects of indiscriminate use of fertilizers ?

1. Addition of pollutants to the soil and water.

2. Destruction of decomposer microorganisms in soil.

3. Nutrient enrichment of water bodies.

4. Creation of algal blooms.

Select the correct answer from the codes given below :

(a) 1, 2 and 3 only

(b) 1, 3 and 4 only

(c) 2 and 4 only

(d) 1, 2, 3 and 4

49. What is/are the characteristics of a water body with cultural eutrophication ?

1. Loss of ecosystem services

2. Loss of flora and fauna

3. Loss of mineral nutrients

Select the correct answer using the code given below:

(a) 1 only

(b) 1 and 2 only

(c) 2 and 3 only

(d) 1, 2 and 3

Downloaded From: http://upscportal.com

Downloaded From: http://upscportal.com

50. What is the central theme of this passage ?

(a) Appropriate legislation is essential to protect the environment.

(b) Modern agriculture is responsible for the destruction of environment.

(c) Improper waste disposal from agriculture can destroy the aquatic ecosystems.

(d) Use of chemical fertilizers is undesirable in agriculture.

Passage – 2

The miseries of the world cannot be cured by physical help only. Until man's nature changes, his physical needs will always arise, and miseries will always be felt, and no amount of physical help will remove them completely. The only solution of the problem is to make mankind pure. Ignorance is the mother of evil and of all the misery we see. Let men have light, let them be pure and spiritually strong and educated; then alone will misery cease in the world. We may convert every house in the country into a charitable asylum, we may fill the land with hospitals, but human misery will continue until man's character changes.

51. According to the passage, which of the following statements is most likely to be true as the reason for man's miseries ?

(a) The poor economic and social conditions prevailing in society.

(b) The refusal on the part of man to change his society.

(c) The absence of physical and material help from his society.

(d) Ever increasing physical needs due to changing social structure.

52. With reference to the passage, the following assumptions have been made:

1. The author gives primary importance to physical and material help in eradicating human misery.

2. Charitable homes, hospitals, etc. can remove human misery to a great extent.

Which of the assumptions is/are valid?

(a) 1 only

(b) 2 only

(c) Both 1 and 2

(d) Neither 1 nor 2

53.

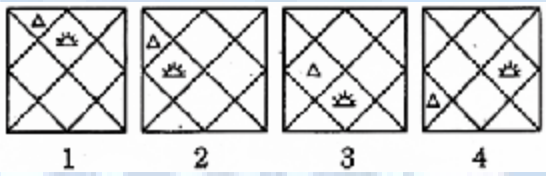

Consider the following figures 1, 2, 3 and 4:

In the figures from 1 to 4 above, two symbols are shown to change their position in a regular direction. Following the same sequence, which one of the following will appear at the fifth stage ?

(a) 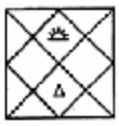

(b) 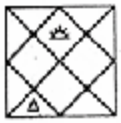

(c) 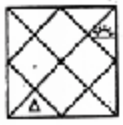

(d) 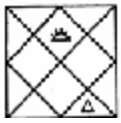

Downloaded From: http://upscportal.com

Downloaded From: http://upscportal.com

Directions for the following 2 (two) items:

In each item, there are two sets of figures; first four figures named Problem figures and next four figures named Answer figures indicated as (a), (b), (c) and (d). The problem figures follow a particular sequence. In accordance with the same, which one of the four answer figures should appear as the fifth figure ?

54.

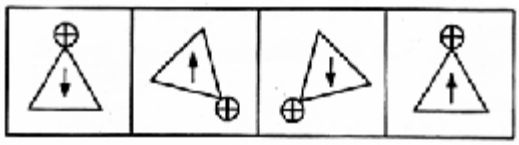

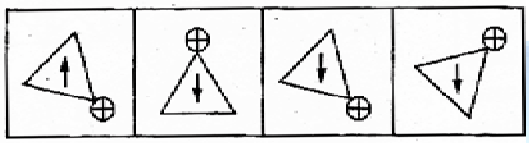

Problem figures:

Answer figures:

(a) (b) (c) (d)

55.

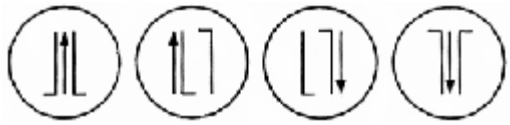

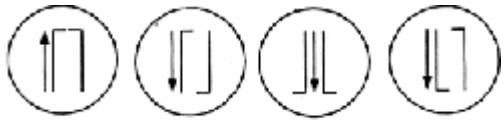

Problem figures:

Answer figures:

(a) (b) (c) (d)

56.

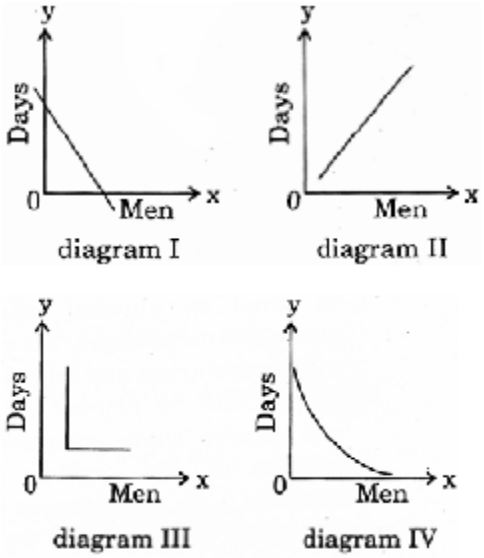

Consider the following diagrams :

x men, working at constant speed, do a certain job in y days. Which one of these diagrams shows the relation between x and y ?

(a) diagram I

(b) diagram II

(c) diagram III

(d) diagram IV

57. Consider the following matrix :

3	370	7
2	224	6
1	730	X

What is the number at 'X' in the above matrix ?

(a) 5

(b) 8

(c) 9

(d) 11

Downloaded From: http://upscportal.com

Downloaded From: http://upscportal.com

58. Four cars are hired at the rate of Rs. 6 per km plus the cost of diesel at Rs. 40 a litre. In this context, consider the details given in the following table:

Car	Mileage (km/l)	Hours	Total Payment (Rs.)
A	8	20	2120
B	10	25	1950
C	9	24	2064
D	11	22	1812

Which car maintained the maximum average speed ?

(a) Car A

(b) Car B

(c) Car C

(d) Car D

59. Examine the following three figures in which the numbers follow a specific patter :

84 81 88

14 12 18 9 ? 11

The missing number (?) in the third figure above is

(a) 7

(b) 16

(c) 21

(d) 28

60.

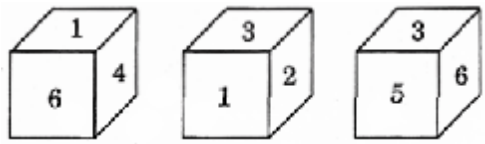

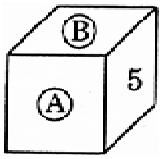

A cube has six numbers marked 1, 2, 3, 4, 5 and 6 on its faces. Three views of the cube are shown below :

What possible numbers can exist on the two faces marked (A) and (B), respectively on the cube ?

(a) 2 and 3

(b) 6 and 1

(c) 1 and 4

(d) 3 and 1

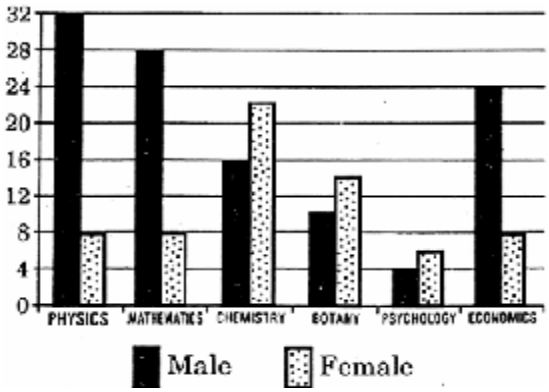

Figure 1 : Number of Professors in selected disciplines in a University by sex

Directions for the following 5 (five) items:

Study the two figures given below and answer the five items that follow :

Downloaded From: http://upscportal.com

Downloaded From: http://upscportal.com

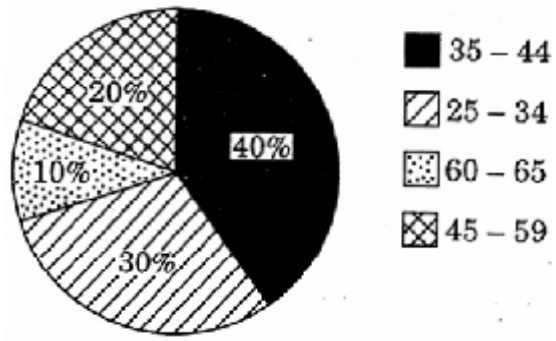

Figure 2 : Age of Physics Professors

61. How many Physics Professors belong to the age group 35 – 44?

(a) 18

(b) 16

(c) 14

(d) 12

62. Which one of the following disciplines has the highest ratio of males to females?

(a) Physics

(b) Mathematics

(c) Chemistry

(d) Economics

63. What percentage of all Psychology Professors are females?

(a) 40%

(b) 50%

(c) 60%

(d) 70%

64. If the number of female Physics professors in the age group 25 – 34 equals 25% of all the Physics Professors in that age group, then what is the number of male Physics Professors in the age group 25 – 34?

(a) 9

(b) 6

(c) 3

(d) 2

65. If the Psychology professors in the University constitute 2% of all the professors in the University, then what is the number of professors in the University?

(a) 400

(b) 500

(c) 600

(d) 700

66.

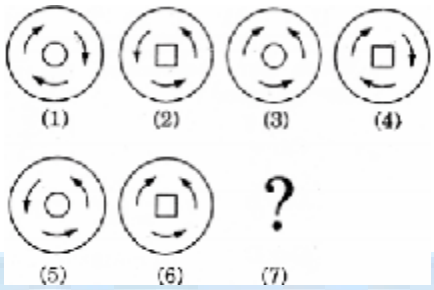

Consider the following figures :

Which one of the following figures would logically come in the 7th position indicated above by a questions mark?

(a) 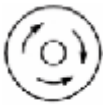

(b) 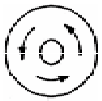

(c) 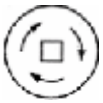

(d) 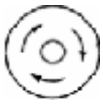

Downloaded From: http://upscportal.com

Downloaded From: http://upscportal.com

Directions for the following 8 (eight) items :

The following eight items (items 67 to 74) are based on three passages in English to test the comprehension of English language and therefore these items do not have Hindi version. Read each passage and answer the items that follow :

English Passage – 1

Seven-year-old Jim came home from the park without his new bicycle. "An old man and a little boy borrowed it", he explained. "They are going to bring it back at four o'clock". His parents were upset that he had given his expensive new bicycle, but were secretly proud of his kindness and faith. Came four o'clock, no bicycle. The parents were anxious. But at 4:30, the door bell rang, and there stood a happy man and a boy, with the bicycle and a box of chocolates. Jim suddenly disappeared into his bedroom, and then came running out. "All right", he said, after examining the bicycle. "You can have your watch back!"

67. When Jim came home without his bicycle, his parents
   (a) were angry with him
   (b) were worried
   (c) did not feel concerned
   (d) were eager to meet the old man and the little boy

68. Jim returned the watch to the old man and the little boy because
   (a) they gave him chocolates.
   (b) his father was proud of him.
   (c) he was satisfied with the condition of his bicycle.
   (d) they were late only by 30 minutes.

English Passage 2

It was already late when we set out for the next town, which according to the map was about fifteen kilometers away on the other side of the hills. There we felt that we would find a bed for the night. Darkness fell soon after we left the village, but luckily we met no one as we drove swiftly along the narrow winding road that led to the hills. As we climbed higher, it became colder and rain began to fall, making it difficult at times to see the road. I asked John, my companion, to drive more slowly. After we had travelled for about twenty kilometers, there was still no sign of the town which was marked on the map. We were beginning to get worried. Then without warning, the car stopped and we found we had run out of petrol.

69. The author asked John to drive more slowly because
   (a) the road led to the hills
   (b) John was an inexperienced driver
   (c) the road was not clearly visible
   (d) they were in wilderness

70. The travelers set out for the town although it was getting dark because
   (a) they were in a hurry
   (b) the next town was a short distance away and was a hill–resort
   (c) they were in wilderness
   (d) the next town was a short distance away and promised a goo and rest for the night

71. The travelers were worried after twenty kilometers because
   (a) it was a lonely countryside
   (b) they probably feared of having lost their way
   (c) the rain began to fall
   (d) it was getting colder as they drove

Downloaded From: http://upscportal.com

Downloaded From: http://upscportal.com

English Passage 3

A shout old lady was walking with her basket down the middle of a street in Petrograd to the great confusion of the traffic and no small peril to herself. It was pointed out to her that the pavement was the place for foot-passengers, but she replied, "I'm going to walk where I like. We've got liberty now". It did not occur to the dear lady that if liberty entitled the foot-passenger to walk down the middle of the road it also entitled the taxi-driver to drive on the pavement, and that the end of such liberty would be universal chaos. Everything would be getting in everybody else's way and nobody would get anywhere. Individual liberty would have become social anarchy.

72. It was pointed out to the lady that she should walk on the pavement because she was
   (a) a pedestrian
   (b) carrying a basket
   (c) stout
   (d) an old lady

73. the lady refused to move from the middle of the street because
   (a) shw was not afraid of being killed
   (b) she felt that she is entitled to do whatever she liked
   (c) she did not like walking on the pavement
   (d) she was confused

74. The old lady failed to realize that
   (a) she was not really free
   (b) her liberty was not unlimited
   (c) she was an old person
   (d) roads are made for motor vehicles only

Directions for the following 6 (six) items:

Given below are six items. Each item describes a situation and is followed by four possible responses. Indicate the response you find most appropriate. Choose only one response for each item. The responses will be evaluated based on the level of appropriateness for the given situation.

Please attempt all the items. There is no penalty for wrong answers for these six items.

75. You are the head of your office. There are certain houses reserved for the allotment to the office staff and you have been given the discretion to do so. A set of rules for the allotment of the houses has been laid down by you and has been made public. Year personal secretary, who is very close to you, comes to you and pleads that as his father is seriously ill, he should be given priority in allotment of a house. The office secretariat that examined the request as per the rules turns down the request and recommends the procedure to be followed according to the rules. You do not want to annoy year personal secretary. In such circumstances, what would you do?
   (a) Call him over to your room and personally explain why the allotment cannot be done.
   (b) Allot the house to him to win his loyalty.
   (c) Agree with the office note to show that you are not biased and that you do not indulge in favouritism.
   (d) Keep the file with you and not pass any orders.

Answer: A /C

Downloaded From: http://upscportal.com

Downloaded From: http://upscportal.com

76. While travelling in a Delhi-registered commercial taxi from Delhi to an adjacent city (another State), your taxi driver informs you that as he has no permit for running the taxi in that city, he will stop at its Transport Office and pay the prescribed fee of Rs. Forty for a day. While paying the fee at the counter you find that the transport clerk is taking an extra fifty rupees for which no receipt is being given. You are in a hurry for your meeting. In such circumstances, what would you do?

(a) Go up to the counter and ask the clerk to give back the money which he has illegally taken.

(b) Do not interfere at all as this is a matter between the taxi driver and the tax authorities.

(c) Take note of the incident and subsequently report the matter to the concerned authorities.

(d) Treat it as a normal affair and simply forget about it.

Answer: A /C

77. A person lives in a far off village which is almost two hours by bus. The villager's neighbor is a very powerful landlord who is trying to occupy the poor villager's land by force. You are the District Magistrate and busy in a meeting called by a local Minister. The villager has come all the way, by bus and on foot, to see you and give an application seeking protection from the powerful landlord. The villager keeps on waiting outside the meeting hall for an hour. You come out of the meeting and are rushing to another meeting. The villager follows you to submit his application. What would you do?

(a) Tell him to wait for another two hours till you come back from your next meeting.

(b) Tell him that the matter is actually to be dealt by a junior officer and that he should give the application to him.

(c) Call one of your senior subordinate officers and ask him to solve the villager's problem.

(d) Quickly take the application form him, ask him a few relevant questions regarding his problem and then proceed to the meeting.

Answer: C/D

78. There is a shortage of sugar in your District where you are the District Magistrate. The Government has ordered that only a maximum amount of 30 kg sugar is to be released for wedding celebrations. A son of your close friend is getting married and your friend requests you to release at least 50 kg sugar for his son's wedding. He expresses annoyance when you tell him about the Government's restrictions on this matter. He feels that since you are the District Magistrate you can release any amount. You do not want to spoil your friendship with him. In such circumstances, how would you deal with the situation?

(a) Release the extra amount of sugar which your friend has requested for.

(b) Refuse your friend the extra amount and strictly follow the rules.

(c) Show your friend the copy of the Government instructions and then persuade him to accept the lower amount as prescribed in the rules.

(d) Advise him to directly apply to the allotting authority and inform him that you do not interfere in this matter.

Answer: C/D

Downloaded From: http://upscportal.com

Downloaded From: http://upscportal.com

79. You are in-charge of implementing the Family Planning programme in an area where there is a strong opposition to the present policy. You want to convince the residents of the need for keeping small families. What would be the best way of communicating this message?

(a) By logically explaining to the residents the need for family planning to improve the health and living standards.

(b) By encouraging late marriages and proper spacing of children.

(c) By offering incentives for adopting family planning devices.

(d) By asking people who have been sterilized or are using contraceptives to directly talk to the residents.

Answer: A /D

80. You are a teacher in a University and are setting a question paper on a particular subject. One of your colleagues, whose son is preparing for the examination on that subject, comes to you and informs you that it is his son's last chance to pass that examination and whether you could help him by indicating what questions are going to be in the examination. In the past, your colleague had helped you in another matter. Year colleague informs you that his son will suffer from depression if he fails in this examination. In such circumstances, what would you do?

(a) In view of the help he had given you, extend your help to him.

(b) Regret that you cannot be of any help to him.

(c) Explain to your colleague that this would be violating the trust of the University authorities and you are not in a position to help him.

(d) Report the conduct of your colleague to the higher authorities.

Answer: C/D

Downloaded From: http://upscportal.com

UPSC PORTAL

Premium Membership

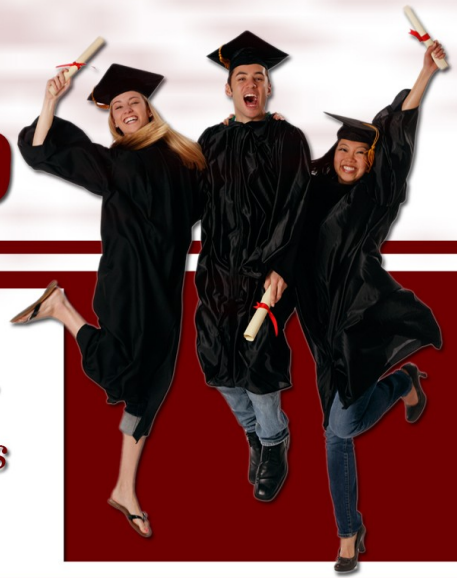

JOINING FEE
₹2,000

For IAS, PCS, and other Competitive Examinations

1. **What you will get:**
   - Current Affairs Magazine (Monthly Hard Copy)
   - Current Affairs MCQs (Included in Magazine)
   - Gist of Yojana, Kurukshetra, PIB, The Hindu, Science Reporter, Miscellaneous (Monthly Hard Copy)
   - Speical Discount on other products, like Study Kits.
   - Online Guidance and Access to E-learning Platform.
   - Telephonic Guidance for 1 year.
2. **Duration:** This is an Yearly Membership which means from joining date to 1 year subscription
3. **Joining Fee:** Rs. 2,000 for One Year, Which is Less than 170 Rs per Month.
4. **Objectives:** Provide Authentic Materials on a single platform with One Year Guidance.

http://upscportal.com/civilservices/premium/member

For Know more Call : +91 9911157134, 011 45041881

UPSCPORTAL PUBLICATIONS

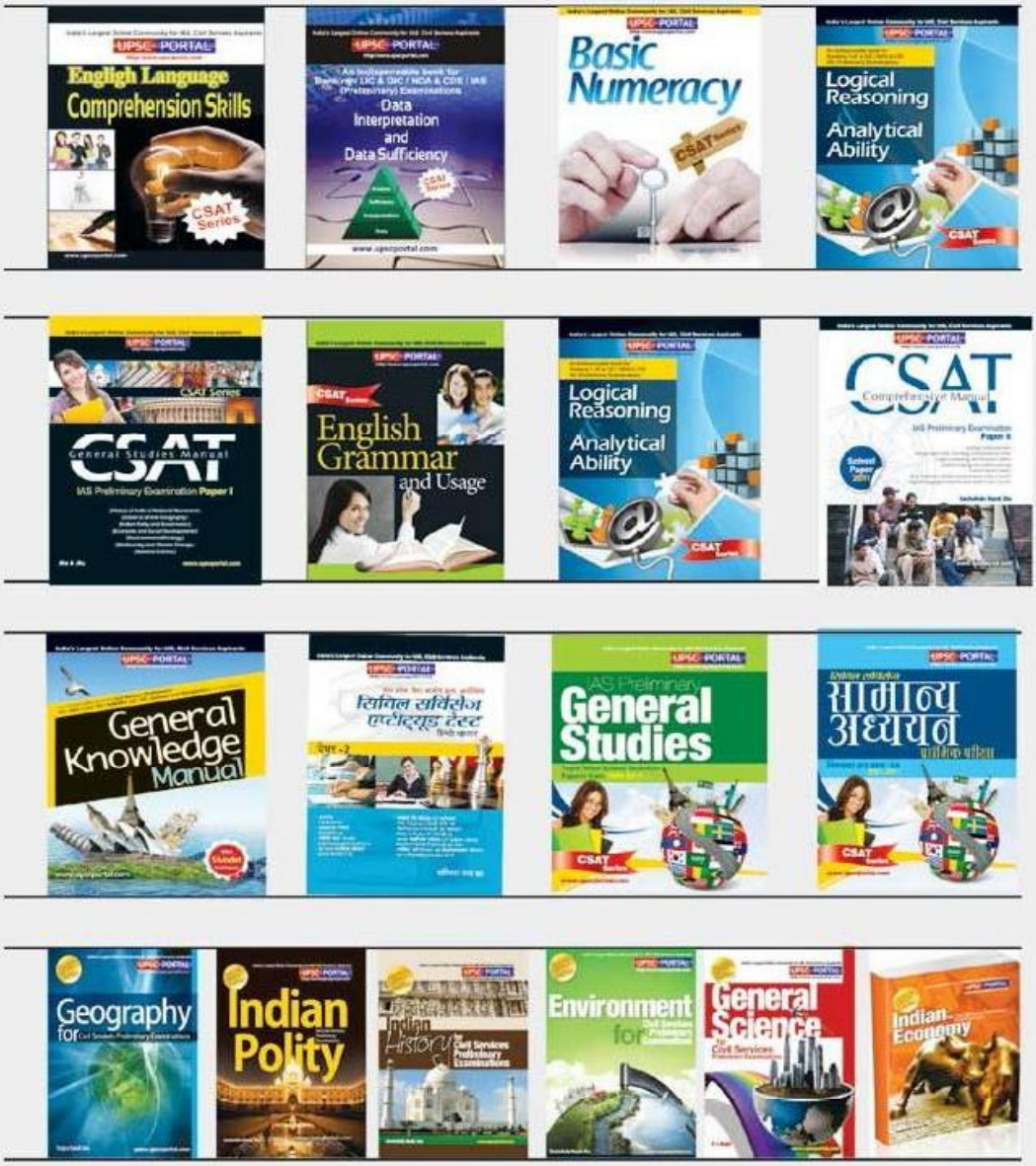

Civil Services Exam (*Preliminary*)

Also Available at: http://www.flipkart.com

Buy Online at: http://upscportal.com/civilservices/order-books

Help Line No. 011- 45151781

UPSCPORTAL PUBLICATIONS

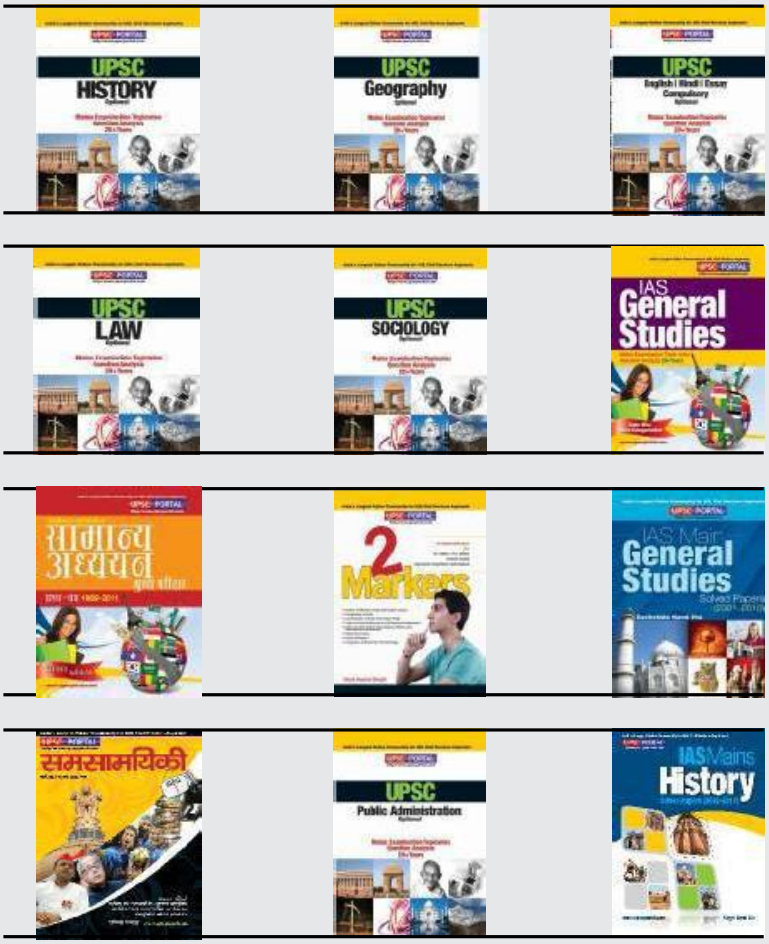

Civil Services Exam (*Mains*)

Also available at: http://www.flipkart.com

Helpline No. 011-45151781

Buy Online at: http://upscportal.com/civilservices/books

OUR MAGAZINE

Civil Services Mentor

May

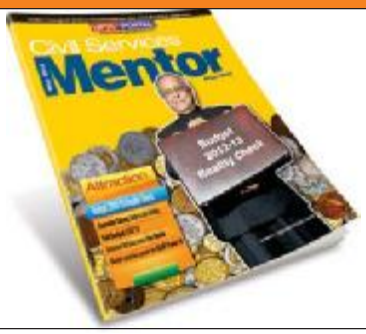

June

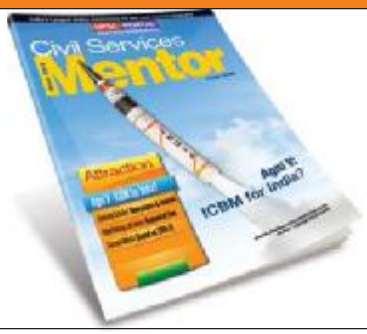

July

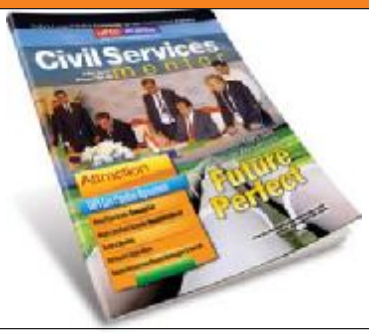

August

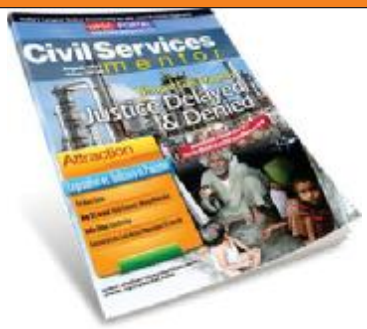

September

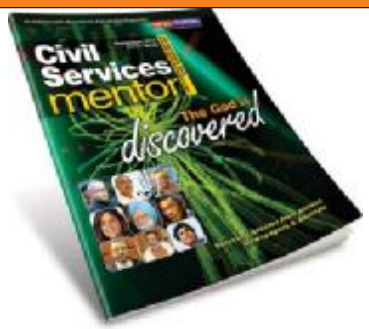

October

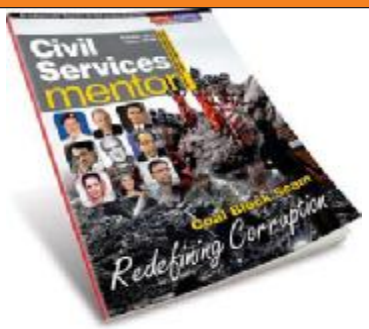

November

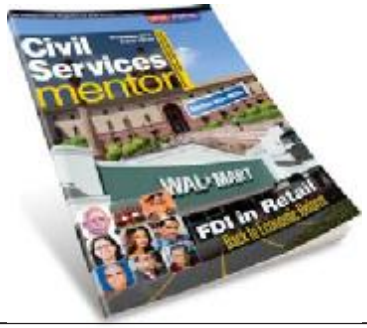

December

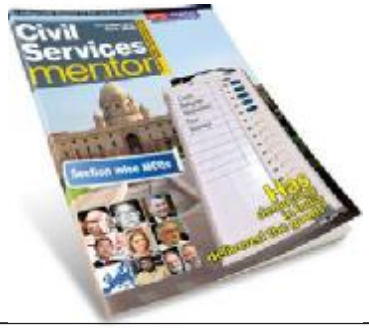

Click Here

Direct Download Free Digital Magazines by UPSCPORTAL.COM

http://www.upscportal.com/civilservices/magazine

KALINJAR PUBLICATION

India's Leading Publisher for Competitive & All Other Books

BOOKS	PRICE
1. English Language Comprehension Skills	₹195
2. Data Interpretation and Data Sufficiency	₹225
3. Basic Numeracy	₹240
4. Logical Reasoning & Analytical Ability	₹230
5. CSAT Paper–I General Studies Question Bank	₹170
6. General Knowledge Manual 2013	₹180
7. English Grammar and Usage	₹220
8. सिविल सर्विसेज एप्टीट्यूड टेस्ट (हिन्दी) गाइड	₹390
9. CSAT Comprehensive Manual	₹650
10. India–2011	₹230
11. General Studies Preliminary Examination Topic Wise Solved Question Paper (1995-2011)	₹250
12. संघ लोक सेवा आयोग सामान्य अध्ययन (प्रारंभिक परीक्षा) विषयवार हल प्रश्न-पत्र (2001-2011)	₹190
13. General Studies Mains Examination Topic Wise Question Analysis (1989-2011)	₹150
14. सामान्य अध्ययन मुख्य परीक्षा प्रश्न-पत्र (1989-2011)	₹220
15. SSC Graduate Level Examination Solved & Practice Paper	₹275
16. A Comprehensive Guide for SSC Graduate Level Examination	₹360
17. Bank PO Planner	₹245
18. Bank PO Practice Set	₹280
19. S.B.I. Probationary Officer (Recruitment Examination 2011)	₹210
20. Geography IAS (Mains) Optional Topic Wise Question Analysis	₹140
21. Sociology IAS (Mains) Optional Topic Wise Question Analysis	₹150
22. Hindi/English/Essay (Mains) Compulsory Topic Wise Question Analysis	₹150
23. Law (Mains) Optional Topic Wise Question Analysis	₹150
24. Public Administration Optional (Mains) Topic Wise Question Analysis	₹150
25. General Studies (IAS) Solved Paper 2001-2011	₹270
26. History (Mains) Optional Topic Wise Question Analysis	₹150
27. 2 Markers for IAS (Mains)/PCS General Study	₹185
28. CDS Solved Papers	₹295
29. Guide for Clerk Grade (IBPS)	₹280
30. Current Affairs–2011	₹250
31. NDA/NA (Solved & Practice Papers)	₹325
32. SCRA (Practice & Solved Papers)	₹325
33. General Science for Civil Services Preliminary Examination	₹250
34. Indian History for Civil Services Preliminary Examination	₹395
35. Environment for Civil Services Preliminary Examination	₹250
36. Indian Polity for Civil Services Preliminary Examination	₹350
37. Geography for Civil Services Preliminary Examination	₹315
38. Indian History MCQ's Series	₹95
39. Indian Polity MCQ's Series	₹95
40. Geography & Environment MCQ's Series	₹160

Click Here to Subscribe PRINT COPY of Civil Services Mentor Magazine
http://civilservicesmentor.com/mag/subscribe

41.	Indian Economy MCQ's Series	₹120
42.	Basic Numeracy MCQ's Series	₹130
43.	Data Interpretation and Data Sufficiency MCQ's Series	₹130
44.	General Science MCQ's	₹120
45.	Logical Reasoning & Analytical Reasoning MCQ's	₹120
46.	CSAT General Studies Manual IAS Preliminary Examination Paper I	₹1025
47.	हिन्दी साहित्य प्रैक्टिस पेपर मुख्य परीक्षा	₹140
48.	Indian Economy for Civil Services Preliminary Examination	₹255
49.	Current Affairs for IAS (PRE) 2012	₹350
50.	भारतीय इतिहास वस्तुनिष्ठ प्रश्न	₹80
51.	भारतीय राजव्यवस्था वस्तुनिष्ठ प्रश्न	₹80
52.	भारत 2012	₹195
53.	India 2012	₹200
54.	समसामयिकी 2012	₹195
55.	सामान्य ज्ञान दिग्दर्शिका	₹265
56.	सामान्य ज्ञान 2013	₹70
57.	General Knowledge 2013	₹75
58.	The Vault of Essay	₹340
59.	Concise General Knowledge	₹75
60.	SSC Work Book	₹80
61.	A Complete Guide for SBI & Associate Banks	₹295
62.	भारतीय स्टेट बैंक क्लर्क भर्ती परीक्षा गाइड	₹290
63.	History (Main) IAS Solved Paper 2002-2011	₹250
64.	SSC (10+2) Level Examination Guide	₹340
65.	The Vault of 1,2,3 & 5 Markers (Part–1)	₹295
66.	The Vault of 1,2,3 & 5 Markers (Part–1I)	₹225
67.	CAPF	₹310
68.	Current Affairs 2012-2013	₹225
69.	IBPS Work Book for Clerk Examination	₹ 90
70.	GS Pre Questions (2006-2012)	₹ 130
71.	Logical & Analytical Ability MCQ	GG₹ 130
72.	NDA Practice Papers	₹ 200
73.	SCRA Practice Papers	₹ 220
74.	CDS Practice Papers	₹ 200
75.	SSC Practice Papers	₹ 175
76.	SSC Success Series History	₹ 80
77.	SSC Success Series Geography	₹ 80
78.	SSC Success Series General Science	₹ 80
79.	SSC Success Series Indian Economy	₹ 80
80.	SSC Success Series Indian Polity	₹ 75
81.	SSC Success Series General Knowledge	₹ 75
82.	SSC Solved Paper	₹175
83.	एस.एस.सी. सक्सेस सीरीज भारतीय इतिहास	₹85
84.	एस.एस.सी. सक्सेस सीरीज भारतीय राजव्यवस्था	₹85
85.	एस.एस.सी. सक्सेस सीरीज भूगोल	₹80

Click Here to Subscribe PRINT COPY of Civil Services Mentor Magazine
http://civilservicesmentor.com/mag/subscribe

UPSCPORTAL Study Kits for IAS, Civil Services & Other Exams

Study Kit for Preliminary Examinations:

- **IAS (Pre) GS Paper 1**
  http://upscportal.com/civilservices/study-kit/ias-pre/csat-paper-1
- **IAS (Pre) GS Paper 2**
  http://upscportal.com/civilservices/study-kit/ias-pre/csat-paper-2
- **GS Foundation Course (PT+ MAINS) for 2014**
  http://upscportal.com/civilservices/study-kit/ias-pre/general-studies-foundation-course

Study Kit for Mains Examinations:

- **Contemporary Issues**
  http://www.upscportal.com/civilservices/study-kit/contemporary-issues-ias-mains
- **Public Administration**
  http://www.upscportal.com/civilservices/study-kit/ias-mains-public-adminstration
- **Essay Writing**
  http://www.upscportal.com/civilservices/study-kit/essay-mains
- **English Grammar & Comprehension**
  http://www.upscportal.com/civilservices/study-kit/ias-mains-english-compulsory
- **History**
  http://www.upscportal.com/civilservices/study-kit/ias-mains-history
- **Philosophy**
  http://upscportal.com/civilservices/study-kit/ias-mains-philosophy
- **Sociology**
  http://upscportal.com/civilservices/study-kit/ias-mains-sociology
- **General Studies**
  http://www.upscportal.com/civilservices/study-kit/gs-mains

Study Kit for UPSC Other Examinations:

- **Indian Police Service Limited Competitive Examination**
  http://www.upscportal.com/civilservices/study-kit/ips-lce
- **Armed Police Forces (CAPF)**
  http://upscportal.com/civilservices/study-kit/capf

Study Kit for Other Examinations:

- **SSC Combined Graduate Level (Tier - I)**
  http://sscportal.in/community/study-kit/cgl
- **SSC Combined Graduate Level Examination (Tier - II)**
  http://sscportal.in/community/study-kit/cgl-tier-2
- **SSC Combined Higher Secondary Level (10+2) Examination**
  http://sscportal.in/community/study-kit/chsle